Graphs and charts

Fruit sales and electronic goods

Fruit sales

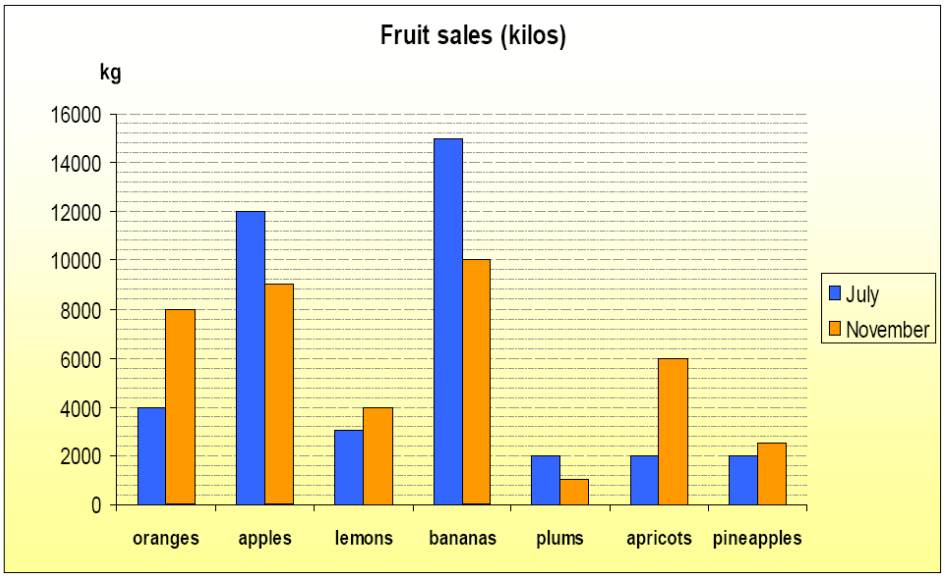

The chart below compares monthly sales for two months from a fruit wholesaler. Check the title, the key and the axes so that you understand the chart.

Write sentences about the changes in fruit sales from July to November. Use the words from the box.

a quarter	a third	doubled	fell by	halved	rose by	tripled

Imports of electronic goods

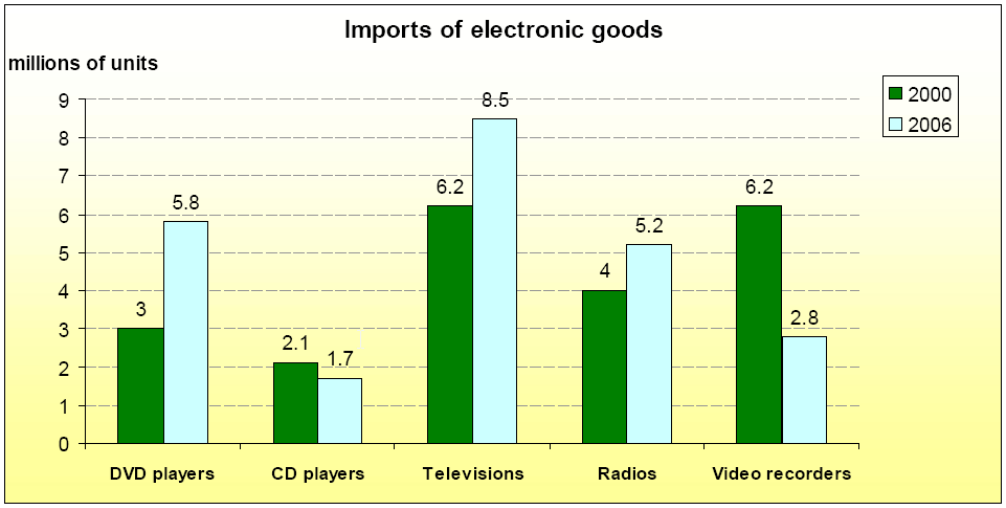

Write sentences about the chart below, which shows changes in the quantities of imports of certain electronic goods. Use the words in the boxes.

a quarter	a third	doubled	fell by
halved	rose by	tripled	

just over	approximately	just under	around
nearly	slightly more than		